Class 10 Maths NCERT Solutions

Chapter 6 - Triangle

Chapter 6 - Triangles Exercise 6.1, 6.2, 6.3, 6.4, 6.5, 6.6 Solutions

Exercise 6.1

Q1 :

Fill in the blanks using correct word given in the brackets:-

(i) All circles are_____. (congruent, similar)

(ii) All squares are_____. (similar, congruent)

(iii) All_____triangles are similar. (isosceles, equilateral)

(iv) Two polygons of the same number of sides are similar, if (a) their corresponding angles are _____ and (b) their corresponding sides are_____. (equal, proportional)

Answer :

(i) Similar

(ii) Similar

(iii) Equilateral

(iv) (a) Equal

(b) Proportional

Q2 :

Give two different examples of pair of

(i) Similar figures

(ii)Non-similar figures

Answer :

(i) Two equilateral triangles with sides 1 cm and 2 cm

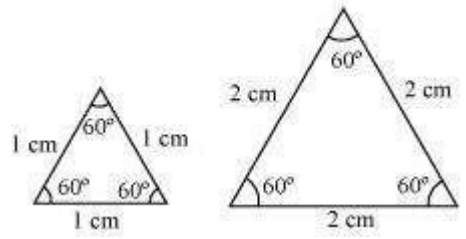

Two squares with sides 1 cm and 2 cm

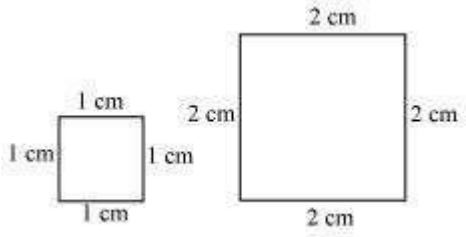

(ii) Trapezium and square

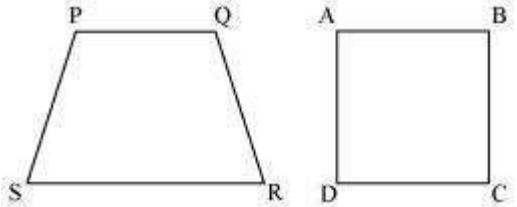

Triangle and parallelogram

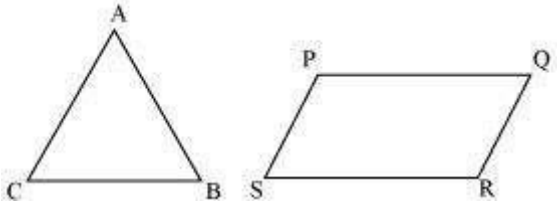

Q3 :

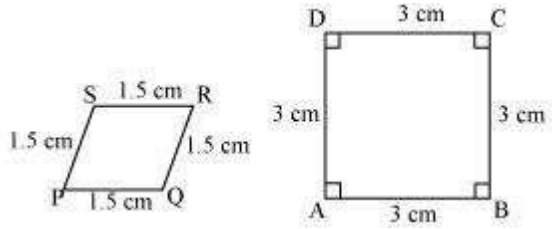

State whether the following quadrilaterals are similar or not:

Answer :

Quadrilateral PQRS and ABCD are not similar as their corresponding sides are proportional, i.e. 1:2, but their corresponding angles are not equal.

Exercise 6.2

Q1 :

In figure.6.17. (i) and (ii), DE || BC. Find EC in (i) and AD in (ii).

(i)

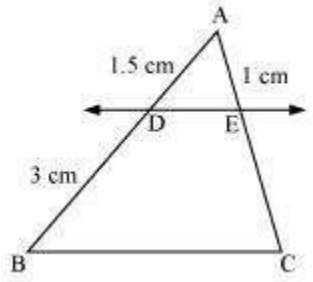

(ii)

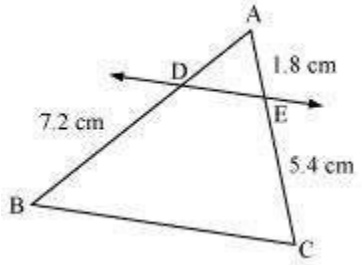

Answer :

(i)

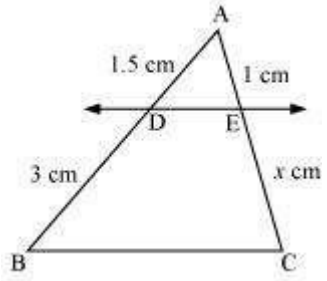

Let EC = x cm

It is given that DE || BC.

By using basic proportionality theorem, we obtain

$$\frac{AD}{DB} = \frac{AE}{EC}$$

$$\frac{1.5}{3} = \frac{1}{x}$$

$$x = \frac{3 \times 1}{1.5}$$

$$x = 2$$

$$\therefore EC = 2 \text{ cm}$$

www.nashad.in

(ii)

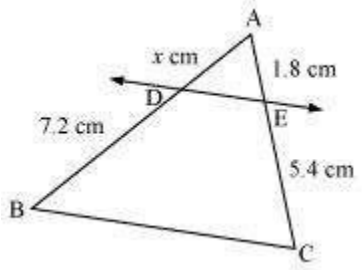

Let AD = x cm

It is given that DE || BC.

By using basic proportionality theorem, we obtain

$$\frac{AD}{DB} = \frac{AE}{EC}$$

$$\frac{x}{7.2} = \frac{1.8}{5.4}$$

$$x = \frac{1.8 \times 7.2}{5.4}$$

$$x = 2.4$$

$$\therefore AD = 2.4 \text{ cm}$$

Q2 :

E and F are points on the sides PQ and PR respectively of a ΔPQR. For each of the following cases, state whether EF || QR.

(i) PE = 3.9 cm, EQ = 3 cm, PF = 3.6 cm and FR = 2.4 cm

(ii) PE = 4 cm, QE = 4.5 cm, PF = 8 cm and RF = 9 cm

(iii)PQ = 1.28 cm, PR = 2.56 cm, PE = 0.18 cm and PF = 0.63 cm

Answer :

(i)

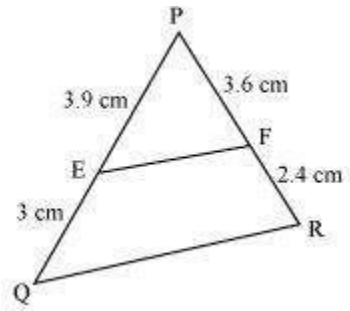

Given that, PE = 3.9 cm, EQ = 3 cm, PF = 3.6 cm, FR = 2.4 cm

$$\frac{PE}{EQ} = \frac{3.9}{3} = 1.3$$

$$\frac{PF}{FR} = \frac{3.6}{2.4} = 1.5$$

Hence, $\frac{PE}{EQ} \neq \frac{PF}{FR}$

Therefore, EF is not parallel to QR.

(ii)

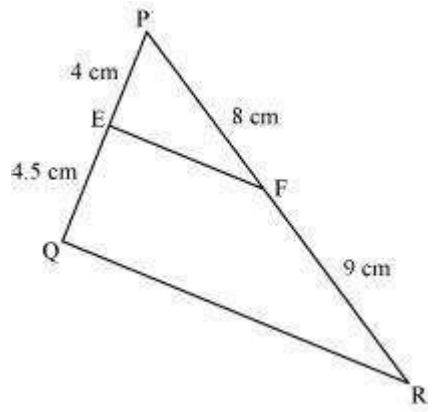

PE = 4 cm, QE = 4.5 cm, PF = 8 cm, RF = 9 cm

$$\frac{PE}{EQ} = \frac{4}{4.5} = \frac{8}{9}$$

$$\frac{PF}{FR} = \frac{8}{9}$$

Hence, $\frac{PE}{EQ} = \frac{PF}{FR}$

Therefore, EF is parallel to QR.

(iii)

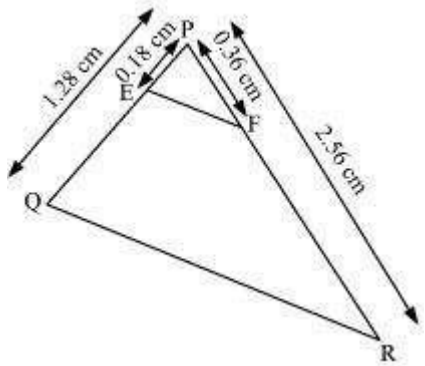

PQ = 1.28 cm, PR = 2.56 cm, PE = 0.18 cm, PF = 0.36 cm

$$\frac{PE}{PQ} = \frac{0.18}{1.28} = \frac{18}{128} = \frac{9}{64}$$

$$\frac{PF}{PR} = \frac{0.36}{2.56} = \frac{9}{64}$$

Hence, $\frac{PE}{PQ} = \frac{PF}{PR}$

Therefore, EF is parallel to QR.

Q3 :

In the following figure, if LM || CB and LN || CD, prove that

$$\frac{AM}{AB} = \frac{AN}{AD}.$$

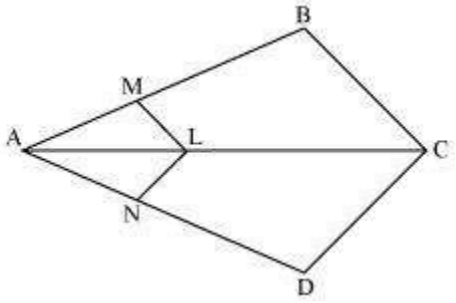

Answer :

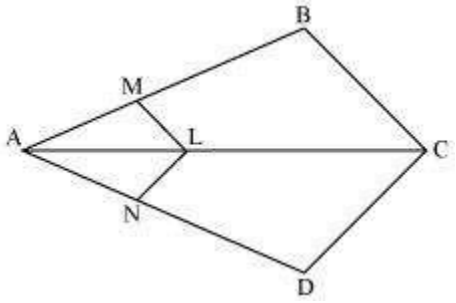

In the given figure, LM || CB

By using basic proportionality theorem, we obtain

$$\frac{AM}{AB} = \frac{AL}{AC} \qquad (i)$$

Similarly, LN || CD

$$\therefore \frac{AN}{AD} = \frac{AL}{AC} \qquad (ii)$$

From (i) and (ii), we obtain

$$\frac{AM}{AB} = \frac{AN}{AD}$$

Q4 :

In the following figure, DE || AC and DF || AE. Prove that

$$\frac{BF}{FE} = \frac{BE}{EC}.$$

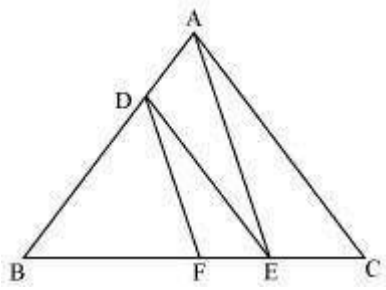

Answer :

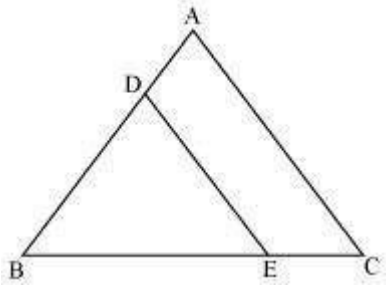

In ΔABC, DE || AC

$$\therefore \frac{BD}{DA} = \frac{BE}{EC} \qquad \text{(Basic Proportionality Theorem)} \qquad (i)$$

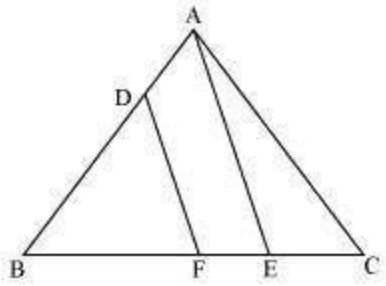

In ΔBAE, $DF \parallel AE$

$$\therefore \frac{BD}{DA} = \frac{BF}{FE} \qquad \text{(Basic Proportionality Theorem)} \qquad (ii)$$

From (i) and (ii), we obtain

$$\frac{BE}{EC} = \frac{BF}{FE}$$

Q5 :

In the following figure, DE || OQ and DF || OR, show that EF || QR.

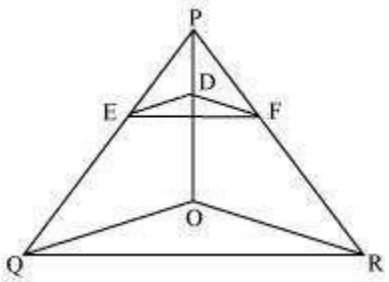

Answer :

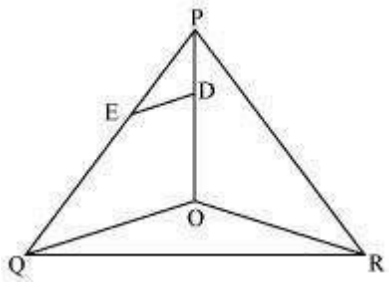

In Δ POQ, DE || OQ

$$\therefore \frac{PE}{EQ} = \frac{PD}{DO} \qquad \text{(Basic proportionality theorem)} \qquad (i)$$

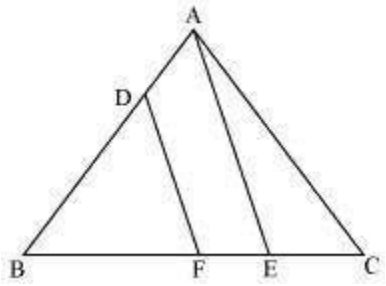

In ΔPOR, $DF \parallel OR$

$\therefore \frac{PF}{FR} = \frac{PD}{DO}$ (Basic proportionality theorem) (ii)

From (i) and (ii), we obtain

$\frac{PE}{EQ} = \frac{PF}{FR}$

$\therefore EF \parallel QR$ (Converse of basic proportionality theorem)

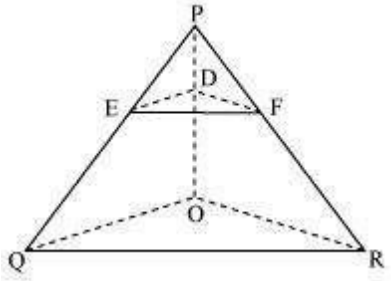

Q6 :

In the following figure, A, B and C are points on OP, OQ and OR respectively such that AB || PQ and AC || PR. Show that BC || QR.

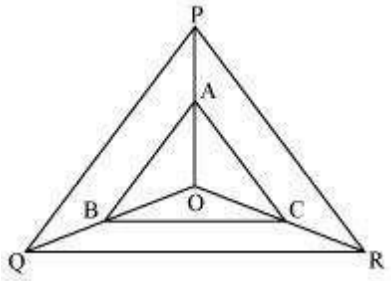

Answer :

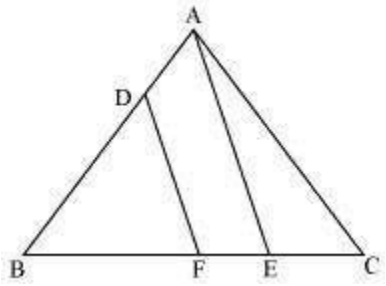

In Δ POQ, AB || PQ

$$\therefore \frac{OA}{AP} = \frac{OB}{BQ} \qquad \text{(Basic proportionality theorem)} \qquad (i)$$

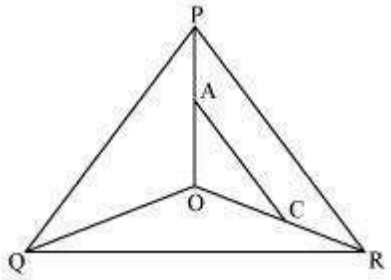

In ΔPOR, $AC \parallel PR$

$$\therefore \frac{OA}{AP} = \frac{OC}{CR} \qquad \text{(By basic proportionality theorem)} \qquad (ii)$$

From (i) and (ii), we obtain

$$\frac{OB}{BQ} = \frac{OC}{CR}$$

$\therefore BC \parallel QR$ (By the converse of basic proportionality theorem)

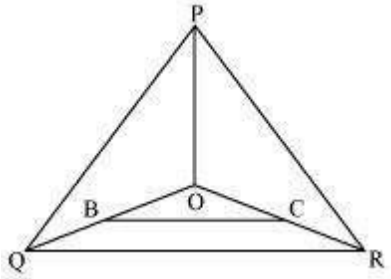

Q7 :

Using Basic proportionality theorem, prove that a line drawn through the mid-points of one side of a triangle parallel to another side bisects the third side. (Recall that you have proved it in Class IX).

Answer :

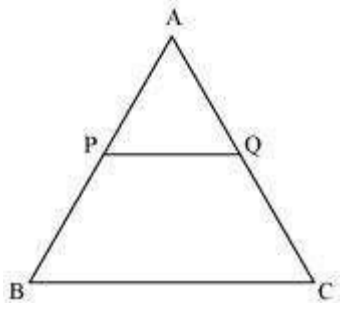

Consider the given figure in which PQ is a line segment drawn through the mid-point P of line AB, such that $PQ \parallel BC$

By using basic proportionality theorem, we obtain

$$\frac{AQ}{QC} = \frac{AP}{PB}$$

$$\frac{AQ}{QC} = \frac{1}{1} \qquad (P \text{ is the mid-point of AB. } \therefore \ AP = PB)$$

$$\Rightarrow AQ = QC$$

Or, Q is the mid-point of AC.

Q8 :

Using Converse of basic proportionality theorem, prove that the line joining the mid-points of any two sides of a triangle is parallel to the third side. (Recall that you have done it in Class IX).

Answer :

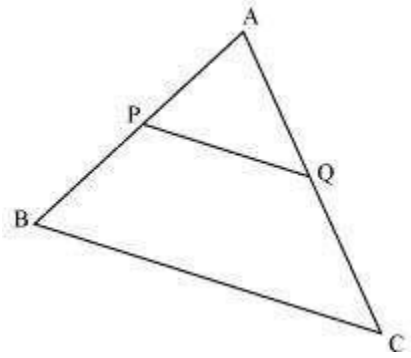

Consider the given figure in which PQ is a line segment joining the mid-points P and Q of line AB and AC respectively.

i.e., AP = PB and AQ = QC

It can be observed that

$$\frac{AP}{PB} = \frac{1}{1}$$

and $\frac{AQ}{QC} = \frac{1}{1}$

$$\therefore \frac{AP}{PB} = \frac{AQ}{QC}$$

Hence, by using basic proportionality theorem, we obtain

$PQ \| BC$

Q9 :

ABCD is a trapezium in which AB || DC and its diagonals intersect each other at the point O. Show that $\frac{AO}{BO} = \frac{CO}{DO}$.

Answer :

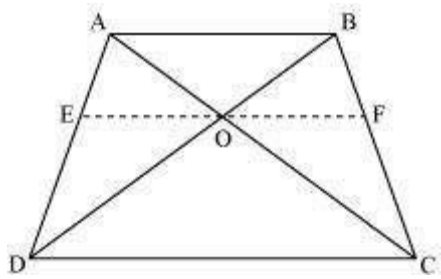

Draw a line EF through point O, such that $EF \| CD$

In ΔADC, $EO \| CD$

By using basic proportionality theorem, we obtain

$$\frac{AE}{ED} = \frac{AO}{OC} \qquad (1)$$

In ΔABD, $OE \| AB$

So, by using basic proportionality theorem, we obtain

$$\frac{ED}{AE} = \frac{OD}{BO}$$

$$\Rightarrow \frac{AE}{ED} = \frac{BO}{OD} \qquad (2)$$

From equations (1) and (2), we obtain

$$\frac{AO}{OC} = \frac{BO}{OD}$$

$$\Rightarrow \frac{AO}{BO} = \frac{OC}{OD}$$

Q10 :

The diagonals of a quadrilateral ABCD intersect each other at the point O such that $\frac{AO}{BO} = \frac{CO}{DO}$. Show that ABCD is a trapezium.

Answer :

Let us consider the following figure for the given question.

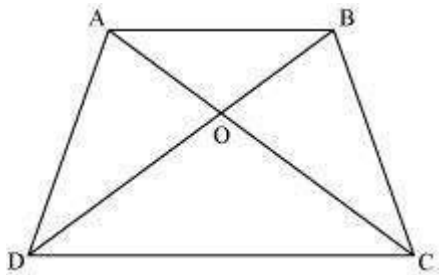

Draw a line OE || AB

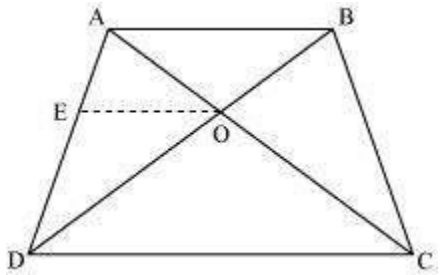

In ΔABD, OE || AB

By using basic proportionality theorem, we obtain

$$\frac{AE}{ED} = \frac{BO}{OD} \qquad (1)$$

However, it is given that

$$\frac{AO}{OC} = \frac{OB}{OD} \qquad (2)$$

From equations (1) and (2), we obtain

$$\frac{AE}{ED} = \frac{AO}{OC}$$

⇒ EO || DC [By the converse of basic proportionality theorem]

⇒ AB || OE || DC

⇒ AB || CD

∴ ABCD is a trapezium.

Exercise 6.3

Q1 :

State which pairs of triangles in the following figure are similar? Write the similarity criterion used by you for answering the question and also write the pairs of similar triangles in the symbolic form:

(i)

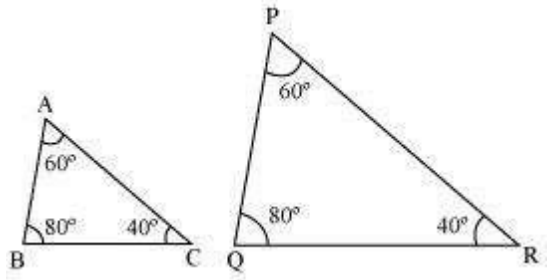

(ii)

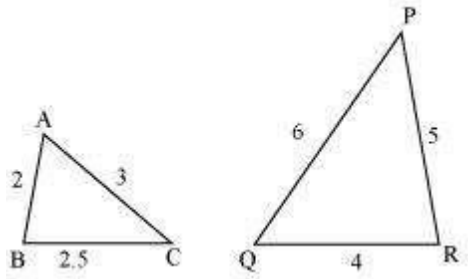

(iii)

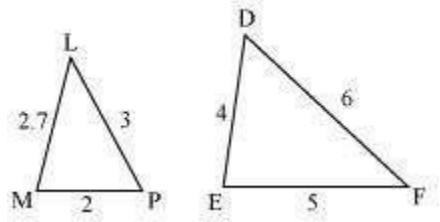

(iv)

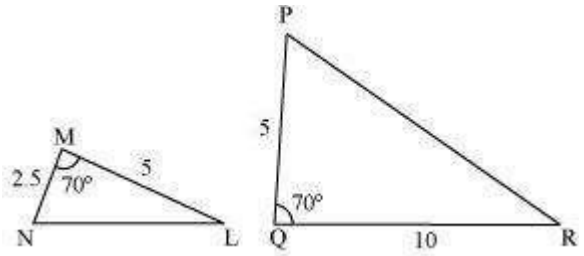

(v)

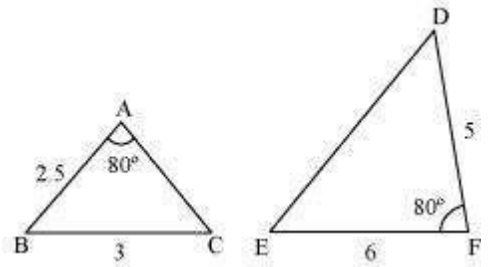

(vi)

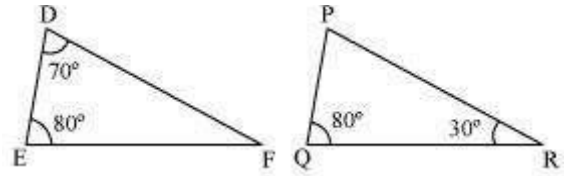

Answer :

(i) ∠A = ∠P = 60°

∠B = ∠Q = 80°

∠C = ∠R = 40°

Therefore, ΔABC Ã¢Ë†Â¼ ΔPQR [By AAA similarity criterion]

$$\frac{AB}{QR} = \frac{BC}{RP} = \frac{CA}{PQ}$$

(ii)

$$\therefore \ \Delta ABC \sim \Delta QRP \qquad [\text{By SSS similarity criterion}]$$

(iii) The given triangles are not similar as the corresponding sides are not proportional.

(iv) In Ã¢Ë†â€ MNL and Ã¢Ë†â€ QPR, we observe that,

$MNQP = MLQR = 12$

Q2 :

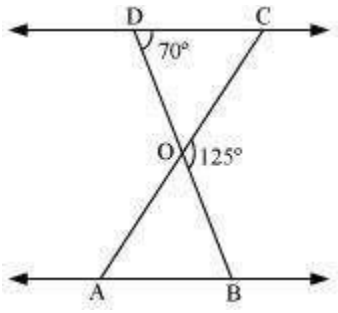

In the following figure, ΔODC a¼ ΔOBA, ∠ BOC = 125° and ∠ CDO = 70°. Find ∠ DOC, ∠ DCO and ∠ OAB

Answer :

DOB is a straight line.

∴ ∠ DOC + ∠ COB = 180°

⇒ ∠ DOC = 180° - 125°

= 55°

In ΔDOC,

∠ DCO + ∠ CDO + ∠ DOC = 180°

(Sum of the measures of the angles of a triangle is 180º.)

⇒ ∠ DCO + 70º + 55º = 180°

⇒ ∠ DCO = 55°

It is given that ΔODC ∠Â¼ ΔOBA.

∴ ∠ OAB = ∠ OCD [Corresponding angles are equal in similar triangles.]

⇒ ∠ OAB = 55°

Q3 :

Diagonals AC and BD of a trapezium ABCD with AB || DC intersect each other at the point O. Using a similarity criterion for two triangles, show that $\frac{AO}{OC} = \frac{OB}{OD}$

Answer :

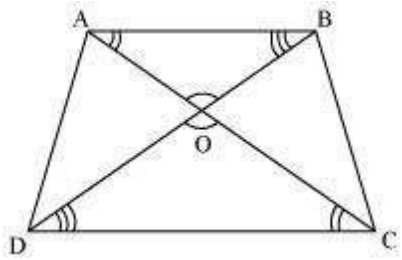

In ΔDOC and ΔBOA,

∠CDO = ∠ABO [Alternate interior angles as AB || CD]

∠DCO = ∠BAO [Alternate interior angles as AB || CD]

∠DOC = ∠BOA [Vertically opposite angles]

∴ ΔDOC Ã¢Ë†Â¼ ΔBOA [AAA similarity criterion]

$$\therefore \frac{DO}{BO} = \frac{OC}{OA} \qquad [\text{Corresponding sides are proportional}]$$

$$\Rightarrow \frac{OA}{OC} = \frac{OB}{OD}$$

Q4 :

In the following figure, $\frac{QR}{QS} = \frac{QT}{PR}$ and $\angle 1 = \angle 2$. **Show that** $\Delta PQS \sim \Delta TQR$

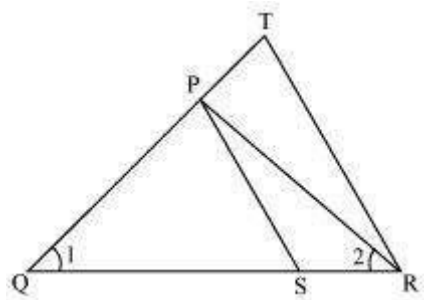

Answer :

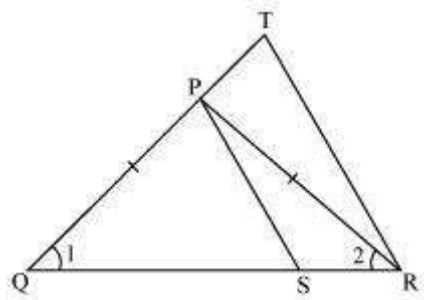

In ΔPQR, ∠PQR = ∠PRQ

∴ PQ = PR (i)

Given,

$$\frac{QR}{QS} = \frac{QT}{PR}$$

Using (i), we obtain

$$\frac{QR}{QS} = \frac{QT}{QP} \qquad (ii)$$

In ΔPQS and ΔTQR,

$$\frac{QR}{QS} = \frac{QT}{QP} \qquad [\text{Using } (ii)]$$

$$\angle Q = \angle Q$$

$$\therefore \Delta PQS \sim \Delta TQR \qquad [\text{SAS similarity criterion}]$$

Q5 :

S and T are point on sides PR and QR of ΔPQR such that ∠ P = ∠ RTS. Show that ΔRPQ ∠Â¼ ΔRTS.

Answer :

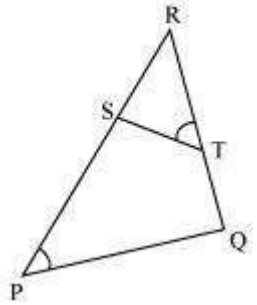

In ΔRPQ and ΔRST,

∠ RTS = ∠ QPS (Given)

∠ R = ∠ R (Common angle)

∴ ΔRPQ a¼ ΔRTS (By AA similarity criterion)

Q6 :

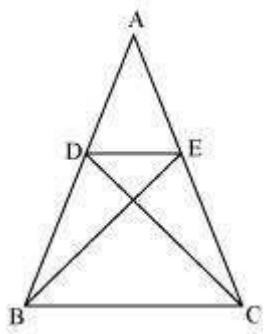

In the following figure, if ΔABE ≅ ΔACD, show that ΔADE a¼ ΔABC.

Answer :

It is given that ΔABE ≅ ΔACD.

∴ AB = AC [By CPCT] (1)

And, AD = AE [By CPCT] (2)

In ΔADE and ΔABC,

$\frac{AD}{AB} = \frac{AE}{AC}$ [Dividing equation (2) by (1)]

∠A = ∠A [Common angle]

∴ ΔADE Ã¢Ë†Â¼ ΔABC [By SAS similarity criterion]

Q7 :

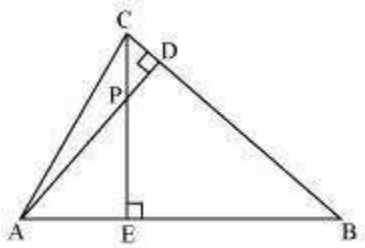

In the following figure, altitudes AD and CE of ΔABC intersect each other at the point P. Show that:

(i) ΔAEP a¼ ΔCDP
(ii) ΔABD a¼ ΔCBE
(iii) ΔAEP a¼ ΔADB
(v) ΔPDC a¼ ΔBEC

Answer :

(i)

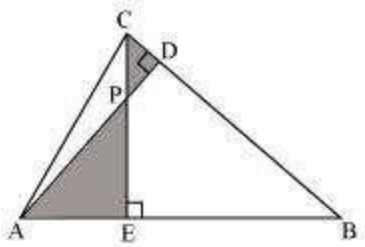

In ΔAEP and ΔCDP,

∠ AEP = ∠ CDP (Each 90°)

∠ APE = ∠ CPD (Vertically opposite angles)

Hence, by using AA similarity criterion,

ΔAEP a¼ ΔCDP

(ii)

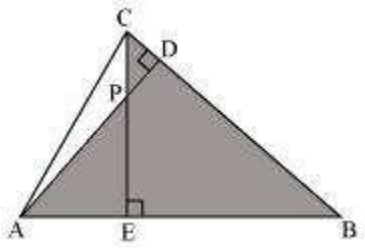

In ΔABD and ΔCBE,

∠ ADB = ∠ CEB (Each 90°)

∠ ABD = ∠ CBE (Common)

Hence, by using AA similarity criterion,

ΔABD a¼ ΔCBE

(iii)

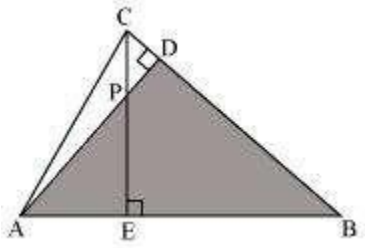

In ΔAEP and ΔADB,

∠ AEP = ∠ ADB (Each 90°)

∠ PAE = ∠ DAB (Common)

Hence, by using AA similarity criterion,

ΔAEP a¼ ΔADB

(iv)

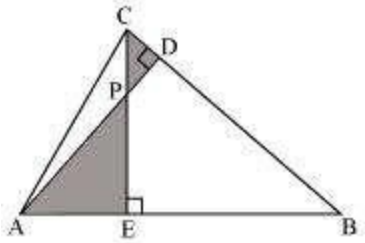

In ΔPDC and ΔBEC,

∠ PDC = ∠ BEC (Each 90°)

∠ PCD = ∠ BCE (Common angle)

Hence, by using AA similarity criterion,

ΔPDC a¼ ΔBEC

Q8 :

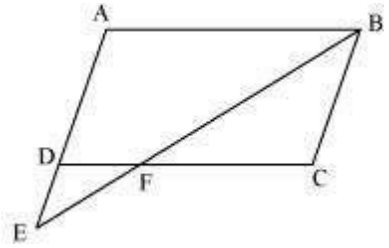

E is a point on the side AD produced of a parallelogram ABCD and BE intersects CD at F. Show that ΔABE ∠Â¼ ΔCFB

Answer :

In ΔABE and ΔCFB,

∠ A = ∠ C (Opposite angles of a parallelogram)

∠ AEB = ∠ CBF (Alternate interior angles as AE || BC)

∴ ΔABE a¼ ΔCFB (By AA similarity criterion)

Q9 :

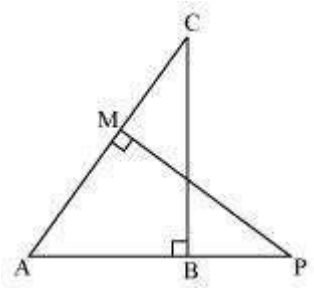

In the following figure, ABC and AMP are two right triangles, right angled at B and M respectively, prove that:

(i) ΔABC Ã¢Ë†Â¼ ΔAMP

(ii) $\frac{CA}{PA} = \frac{BC}{MP}$

Answer :

In ΔABC and ΔAMP,

∠ABC = ∠AMP (Each 90°)

∠A = ∠A (Common)

∴ ΔABC Ã¢Ë†Â¼ ΔAMP (By AA similarity criterion)

$\Rightarrow \frac{CA}{PA} = \frac{BC}{MP}$ (Corresponding sides of similar triangles are proportional)

Q10 :

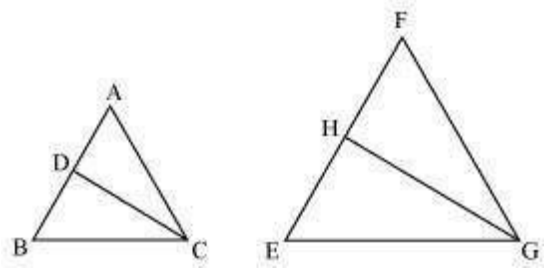

CD and GH are respectively the bisectors of ∠ACB and ∠EGF such that D and H lie on sides AB and FE of ΔABC and ΔEFG respectively. If ΔABC Ã¢Ë†Â¼ ΔFEG, Show that:

(i) $\frac{CD}{GH} = \frac{AC}{FG}$

(ii) ΔDCB Ã¢Ë†Â¼ ΔHGE

(iii) ΔDCA Ã¢Ë†Â¼ ΔHGF

Answer :

It is given that ΔABC Ã¢Ë†Â¼ ΔFEG.

∴ ∠A = ∠F, ∠B = ∠E, and ∠ACB = ∠FGE

∠ACB = ∠FGE

∴ ∠ACD = ∠FGH (Angle bisector)

And, ∠DCB = ∠HGE (Angle bisector)

In ΔACD and ΔFGH,

∠A = ∠F (Proved above)

∠ACD = ∠FGH (Proved above)

∴ ΔACD Ã¢Ë†Â¼ ΔFGH (By AA similarity criterion)

$$\Rightarrow \frac{CD}{GH} = \frac{AC}{FG}$$

In ΔDCB and ΔHGE,

∠DCB = ∠HGE (Proved above)

∠B = ∠E (Proved above)

∴ ΔDCB Ã¢Ë†Â¼ ΔHGE (By AA similarity criterion)

In ΔDCA and ΔHGF,

∠ACD = ∠FGH (Proved above)

∠A = ∠F (Proved above)

∴ ΔDCA Ã¢Ë†Â¼ ΔHGF (By AA similarity criterion)

Q11 :

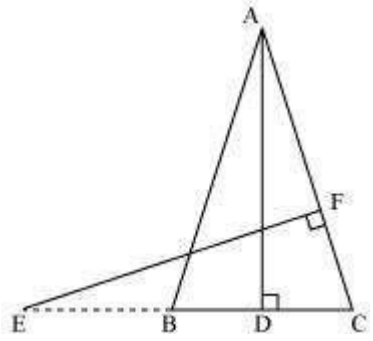

In the following figure, E is a point on side CB produced of an isosceles triangle ABC with AB = AC. If AD ⊥ BC and EF ⊥ AC, prove that ΔABD a¼ ΔECF

Answer :

It is given that ABC is an isosceles triangle.

∴ AB = AC

⇒ ∠ ABD = ∠ ECF

In ΔABD and ΔECF,

∠ ADB = ∠ EFC (Each 90°)

∠ BAD = ∠ CEF (Proved above)

∴ ΔABD ∠Â¼ ΔECF (By using AA similarity criterion)

Q12 :

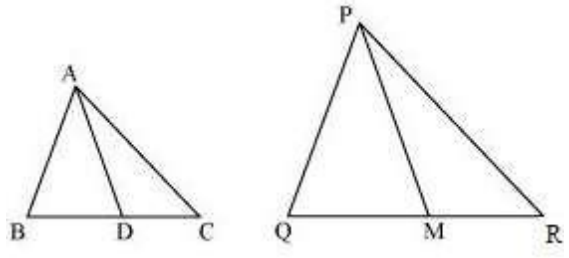

Sides AB and BC and median AD of a triangle ABC are respectively proportional to sides PQ and QR and median PM of ΔPQR (see the given figure). Show that ΔABC ∠Â¼ ΔPQR.

Answer :

Median divides the opposite side.

∴ $BD = \frac{BC}{2}$ and $QM = \frac{QR}{2}$

Given that,

$$\frac{AB}{PQ} = \frac{BC}{QR} = \frac{AD}{PM}$$

$$\Rightarrow \frac{AB}{PQ} = \frac{\frac{1}{2}BC}{\frac{1}{2}QR} = \frac{AD}{PM}$$

$$\Rightarrow \frac{AB}{PQ} = \frac{BD}{QM} = \frac{AD}{PM}$$

In ΔABD and ΔPQM,

$\frac{AB}{PQ} = \frac{BD}{QM} = \frac{AD}{PM}$ (Proved above)

∴ ΔABD Ã¢Ë†Â¼ ΔPQM (By SSS similarity criterion)

⇒ ∠ABD = ∠PQM (Corresponding angles of similar triangles)

In ΔABC and ΔPQR,

∠ABD = ∠PQM (Proved above)

$$\frac{AB}{PQ} = \frac{BC}{QR}$$

∴ ΔABC Ã¢Ë†Â¼ ΔPQR (By SAS similarity criterion)

Q13 :

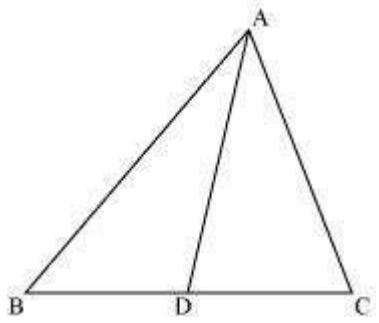

D is a point on the side BC of a triangle ABC such that ∠ADC = ∠BAC. Show that $CA^2 = CB.CD.$

Answer :

In ΔADC and ΔBAC,

∠ADC = ∠BAC (Given)

∠ACD = ∠BCA (Common angle)

∴ ΔADC Ã¢Ë†Â¼ ΔBAC (By AA similarity criterion)

We know that corresponding sides of similar triangles are in proportion.

$$\therefore \frac{CA}{CB} = \frac{CD}{CA}$$
$$\Rightarrow CA^2 = CB \times CD$$

Q14 :

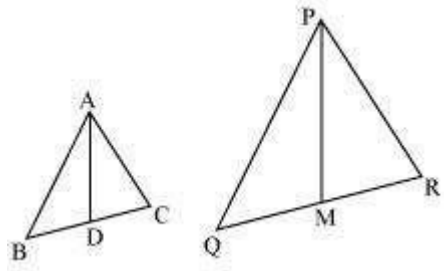

Sides AB and AC and median AD of a triangle ABC are respectively proportional to sides PQ and PR and median PM of another triangle PQR. Show that $\Delta ABC \sim \Delta PQR$

Answer:

Given that,

$$\frac{AB}{PQ} = \frac{AC}{PR} = \frac{AD}{PM}$$

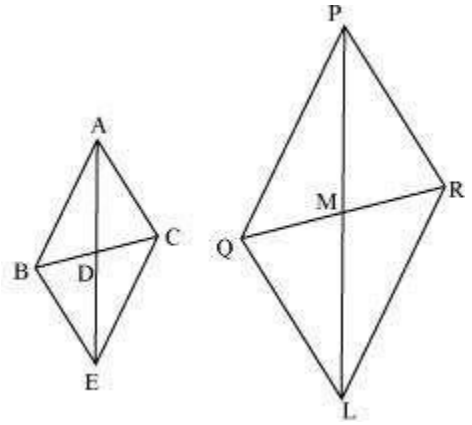

Let us extend AD and PM up to point E and L respectively, such that AD = DE and PM = ML. Then, join B to E, C to E, Q to L, and R to L.

We know that medians divide opposite sides.

Therefore, BD = DC and QM = MR

Also, AD = DE (By construction)

And, PM = ML (By construction)

In quadrilateral ABEC, diagonals AE and BC bisect each other at point D.

Therefore, quadrilateral ABEC is a parallelogram.

∴ AC = BE and AB = EC (Opposite sides of a parallelogram are equal)

Similarly, we can prove that quadrilateral PQLR is a parallelogram and PR = QL, PQ = LR

It was given that

$$\frac{AB}{PQ} = \frac{AC}{PR} = \frac{AD}{PM}$$

$$\Rightarrow \frac{AB}{PQ} = \frac{BE}{QL} = \frac{2AD}{2PM}$$

$$\Rightarrow \frac{AB}{PQ} = \frac{BE}{QL} = \frac{AE}{PL}$$

∴ ΔABE Ã¢Ë†Â¼ ΔPQL (By SSS similarity criterion)

We know that corresponding angles of similar triangles are equal.

∴ ∠BAE = ∠QPL … (1)

Similarly, it can be proved that ΔAEC Ã¢Ë†Â¼ ΔPLR and

∠CAE = ∠RPL … (2)

Adding equation (1) and (2), we obtain

∠BAE + ∠CAE = ∠QPL + ∠RPL

⇒ ∠CAB = ∠RPQ … (3)

In ΔABC and ΔPQR,

$\frac{AB}{PQ} = \frac{AC}{PR}$ (Given)

∠CAB = ∠RPQ [Using equation (3)]

∴ ΔABC Ã¢Ë†Â¼ ΔPQR (By SAS similarity criterion)

Q15 :

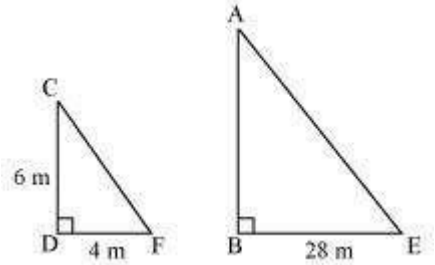

A vertical pole of a length 6 m casts a shadow 4m long on the ground and at the same time a tower casts a shadow 28 m long. Find the height of the tower.

Answer :

Let AB and CD be a tower and a pole respectively.

Let the shadow of BE and DF be the shadow of AB and CD respectively.

At the same time, the light rays from the sun will fall on the tower and the pole at the same angle.

Therefore, ∠DCF = ∠BAE

And, ∠DFC = ∠BEA

∠CDF = ∠ABE (Tower and pole are vertical to the ground)

∴ ΔABE Ã¢Ë†Â¼ ΔCDF (AAA similarity criterion)

$$\Rightarrow \frac{AB}{CD} = \frac{BE}{DF}$$
$$\Rightarrow \frac{AB}{6\text{ m}} = \frac{28}{4}$$
$$\Rightarrow AB = 42\text{ m}$$

Therefore, the height of the tower will be 42 metres.

Q16 :

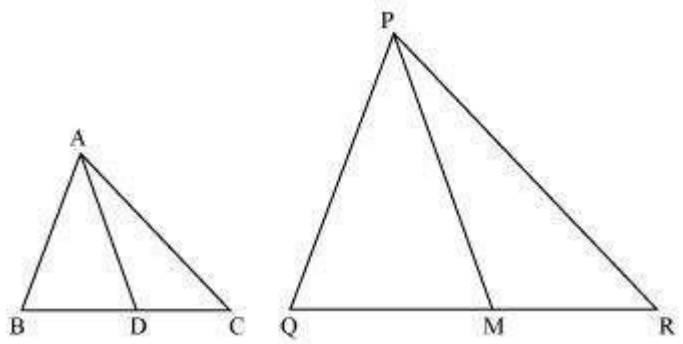

If AD and PM are medians of triangles ABC and PQR, respectively where $\Delta ABC \sim \Delta PQR$ prove tha t $\frac{AB}{PQ} = \frac{AD}{PM}$

Answer :

It is given that ΔABC Ã¢Ë†Â¼ ΔPQR

We know that the corresponding sides of similar triangles are in proportion.

$$\therefore \frac{AB}{PQ} = \frac{AC}{PR} = \frac{BC}{QR} \quad \text{... (1)}$$

Also, ∠A = ∠P, ∠B = ∠Q, ∠C = ∠R ... (2)

Since AD and PM are medians, they will divide their opposite sides.

$$\therefore BD = \frac{BC}{2} \text{ and } QM = \frac{QR}{2} \quad \text{... (3)}$$

From equations (1) and (3), we obtain

$$\frac{AB}{PQ} = \frac{BD}{QM} \quad \text{... (4)}$$

In ΔABD and ΔPQM,

∠B = ∠Q [Using equation (2)]

$\frac{AB}{PQ} = \frac{BD}{QM}$ [Using equation (4)]

∴ ΔABD Ã¢Ë†Â¼ ΔPQM (By SAS similarity criterion)

$\Rightarrow \frac{AB}{PQ} = \frac{BD}{QM} = \frac{AD}{PM}$

Exercise 6.4

Q1 :

Let $\Delta ABC \sim \Delta DEF$ and their areas be, respectively, 64 cm² and 121 cm². If EF = 15.4 cm, find BC.

Answer :

It is given that $\Delta ABC \sim \Delta DEF$.

$$\therefore \frac{ar(\Delta ABC)}{ar(\Delta DEF)} = \left(\frac{AB}{DE}\right)^2 = \left(\frac{BC}{EF}\right)^2 = \left(\frac{AC}{DF}\right)^2$$

Given that,

$EF = 15.4 \text{ cm},$

$ar(\Delta ABC) = 64 \text{ cm}^2,$

$ar(\Delta DEF) = 121 \text{ cm}^2$

$$\therefore \frac{ar(ABC)}{ar(DEF)} = \left(\frac{BC}{EF}\right)^2$$

$$\Rightarrow \left(\frac{64 \text{ cm}^2}{121 \text{ cm}^2}\right) = \frac{BC^2}{(15.4 \text{ cm})^2}$$

$$\Rightarrow \frac{BC}{15.4} = \left(\frac{8}{11}\right)\text{cm}$$

$$\Rightarrow BC = \left(\frac{8 \times 15.4}{11}\right)\text{cm} = (8 \times 1.4)\text{cm} = 11.2\text{cm}$$

Q2 :

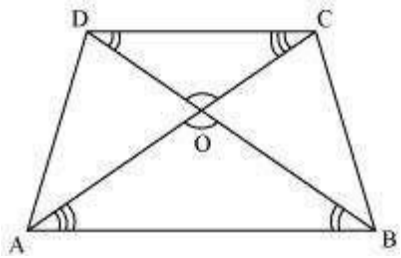

Diagonals of a trapezium ABCD with AB || DC intersect each other at the point O. If AB = 2CD, find the ratio of the areas of triangles AOB and COD.

Answer :

Since AB || CD,

∴ ∠OAB = ∠OCD and ∠OBA = ∠ODC (Alternate interior angles)

In ΔAOB and ΔCOD,

∠AOB = ∠COD (Vertically opposite angles)

∠OAB = ∠OCD (Alternate interior angles)

∠OBA = ∠ODC (Alternate interior angles)

∴ ΔAOB Ã¢Ë†Â¼ ΔCOD (By AAA similarity criterion)

$$\therefore \frac{\text{ar}(\Delta AOB)}{\text{ar}(\Delta COD)} = \left(\frac{AB}{CD}\right)^2$$

Since AB = 2 CD,

$$\therefore \frac{\text{ar}(\Delta AOB)}{\text{ar}(\Delta COD)} = \left(\frac{2\,CD}{CD}\right)^2 = \frac{4}{1} = 4:1$$

Q3 :

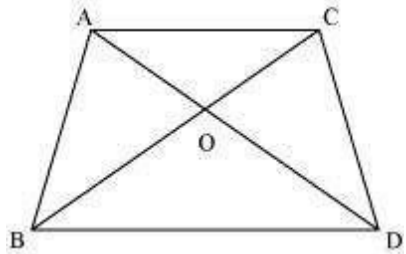

In the following figure, ABC and DBC are two triangles on the same base BC. If AD intersects BC at O, show that $\frac{\text{area}(\Delta ABC)}{\text{area}(\Delta DBC)} = \frac{AO}{DO}$

Answer :

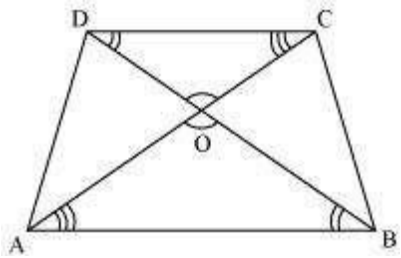

Let us draw two perpendiculars AP and DM on line BC.

We know that area of a triangle = $\frac{1}{2} \times \text{Base} \times \text{Height}$

$$\therefore \frac{ar(\Delta ABC)}{ar(\Delta DBC)} = \frac{\frac{1}{2} BC \times AP}{\frac{1}{2} BC \times DM} = \frac{AP}{DM}$$

In ΔAPO and ΔDMO,

∠APO = ∠DMO (Each = 90°)

∠AOP = ∠DOM (Vertically opposite angles)

∴ ΔAPO Ã¢Ë†Â¼ ΔDMO (By AA similarity criterion)

$$\therefore \frac{AP}{DM} = \frac{AO}{DO}$$

$$\Rightarrow \frac{ar(\Delta ABC)}{ar(\Delta DBC)} = \frac{AO}{DO}$$

Q4 :

If the areas of two similar triangles are equal, prove that they are congruent.

Answer :

Let us assume two similar triangles as ΔABC Ã¢Ë†Â¼ ΔPQR.

$$\frac{ar(\Delta ABC)}{ar(\Delta PQR)} = \left(\frac{AB}{PQ}\right)^2 = \left(\frac{BC}{QR}\right)^2 = \left(\frac{AC}{PR}\right)^2 \qquad (1)$$

Given that, $ar(\Delta ABC) = ar(\Delta PQR)$

$$\Rightarrow \frac{ar(\Delta ABC)}{ar(\Delta PQR)} = 1$$

Putting this value in equation (1), we obtain

$$1 = \left(\frac{AB}{PQ}\right)^2 = \left(\frac{BC}{QR}\right)^2 = \left(\frac{AC}{PR}\right)^2$$

$\Rightarrow AB = PQ,\ BC = QR,$ and $AC = PR$

$\therefore \Delta ABC \cong \Delta PQR$ (By SSS congruence criterion)

Q5 :

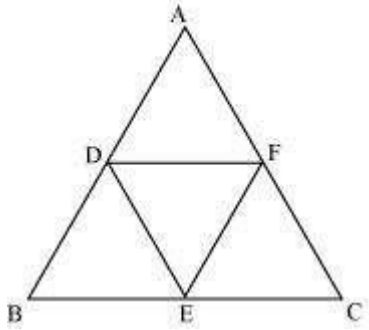

D, E and F are respectively the mid-points of sides AB, BC and CA of ΔABC. Find the ratio of the area of ΔDEF and ΔABC.

Answer :

D and E are the mid-points of ΔABC.

$\therefore DE \parallel AC$ and $DE = \frac{1}{2}AC$

In ΔBED and ΔBCA,

$\angle BED = \angle BCA$ (Corresponding angles)

$\angle BDE = \angle BAC$ (Corresponding angles)

$\angle EBD = \angle CBA$ (Common angles)

$\therefore \Delta BED \sim \Delta BCA$ (AAA similarity criterion)

$$\frac{ar(\Delta BED)}{ar(\Delta BCA)} = \left(\frac{DE}{AC}\right)^2$$

$$\Rightarrow \frac{ar(\Delta BED)}{ar(\Delta BCA)} = \frac{1}{4}$$

$$\Rightarrow ar(\Delta BED) = \frac{1}{4}ar(\Delta BCA)$$

Similarly, $ar(\Delta CFE) = \frac{1}{4}ar(CBA)$ and $ar(\Delta ADF) = \frac{1}{4}ar(\Delta ABC)$

Also, $ar(\Delta DEF) = ar(\Delta ABC) - [ar(\Delta BED) + ar(\Delta CFE) + ar(\Delta ADF)]$

$$\Rightarrow ar(\Delta DEF) = ar(\Delta ABC) - \frac{3}{4}ar(\Delta ABC) = \frac{1}{4}ar(\Delta ABC)$$

$$\Rightarrow \frac{ar(\Delta DEF)}{ar(\Delta ABC)} = \frac{1}{4}$$

Q6 :

Prove that the ratio of the areas of two similar triangles is equal to the square of the ratio of their corresponding medians.

Answer :

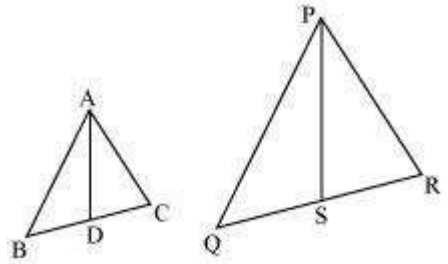

Let us assume two similar triangles as ΔABC Ã¢Ë†Â¼ ΔPQR. Let AD and PS be the medians of these triangles.

∵ ΔABC Ã¢Ë†Â¼ ΔPQR

$$\therefore \frac{AB}{PQ} = \frac{BC}{QR} = \frac{AC}{PR} \quad ...(1)$$

∠A = ∠P, ∠B = ∠Q, ∠C = ∠R ... (2)

Since AD and PS are medians,

∴ BD = DC = $\frac{BC}{2}$

And, QS = SR = $\frac{QR}{2}$

Equation (1) becomes

$$\frac{AB}{PQ} = \frac{BD}{QS} = \frac{AC}{PR} \quad ... (3)$$

In ΔABD and ΔPQS,

∠B = ∠Q [Using equation (2)]

And, $\frac{AB}{PQ} = \frac{BD}{QS}$ [Using equation (3)]

∴ ΔABD Ã¢Ë†Â¼ ΔPQS (SAS similarity criterion)

Therefore, it can be said that

$$\frac{AB}{PQ} = \frac{BD}{QS} = \frac{AD}{PS} \quad ... (4)$$

$$\frac{ar(\Delta ABC)}{ar(\Delta PQR)} = \left(\frac{AB}{PQ}\right)^2 = \left(\frac{BC}{QR}\right)^2 = \left(\frac{AC}{PR}\right)^2$$

From equations (1) and (4), we may find that

$$\frac{AB}{PQ} = \frac{BC}{QR} = \frac{AC}{PR} = \frac{AD}{PS}$$

And hence,

$$\frac{ar(\Delta ABC)}{ar(\Delta PQR)} = \left(\frac{AD}{PS}\right)^2$$

Q7 :

Prove that the area of an equilateral triangle described on one side of a square is equal to half the area of the equilateral triangle described on one of its diagonals.

Answer :

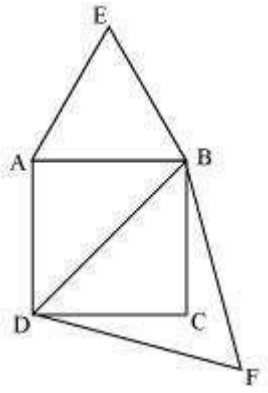

Let ABCD be a square of side a.

Therefore, its diagonal $= \sqrt{2}a$

Two desired equilateral triangles are formed as ΔABE and ΔDBF.

Side of an equilateral triangle, ΔABE, described on one of its sides = *a*

Side of an equilateral triangle, ΔDBF, described on one of its diagonals $= \sqrt{2}a$

We know that equilateral triangles have all its angles as 60 º and all its sides of the same length. Therefore, all equilateral triangles are similar to each other. Hence, the ratio between the areas of these triangles will be equal to the square of the ratio between the sides of these triangles.

$$\frac{\text{Area of } \Delta \text{ABE}}{\text{Area of } \Delta \text{DBF}} = \left(\frac{a}{\sqrt{2}a}\right)^2 = \frac{1}{2}$$

Q8 :

ABC and BDE are two equilateral triangles such that D is the mid-point of BC. Ratio of the area of triangles ABC and BDE is

(A) 2 : 1

(B) 1 : 2

(C) 4 : 1

(D) 1 : 4

Answer :

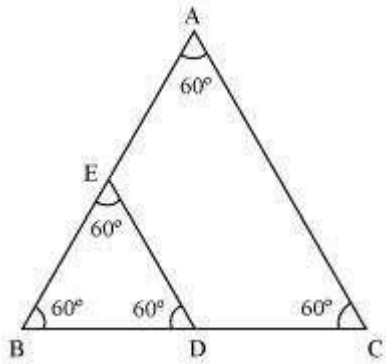

We know that equilateral triangles have all its angles as 60 º and all its sides of the same length. Therefore, all equilateral triangles are similar to each other. Hence, the ratio between the areas of these triangles will be equal to the square of the ratio between the sides of these triangles.

Let side of ΔABC = *x*

Therefore, side of $\Delta BDE = \frac{x}{2}$

$$\therefore \frac{\text{area}(\Delta ABC)}{\text{area}(\Delta BDE)} = \left(\frac{x}{\frac{x}{2}}\right)^2 = \frac{4}{1}$$

Hence, the correct answer is (C).

Q9 :

Sides of two similar triangles are in the ratio 4 : 9. Areas of these triangles are in the ratio

(A) 2 : 3

(B) 4 : 9

(C) 81 : 16

(D) 16 : 81

Answer :

If two triangles are similar to each other, then the ratio of the areas of these triangles will be equal to the square of the ratio of the corresponding sides of these triangles.

It is given that the sides are in the ratio 4:9.

Therefore, ratio between areas of these triangles = $\left(\frac{4}{9}\right)^2 = \frac{16}{81}$

Hence, the correct answer is (D).

Exercise 6.5

Q1 :

Sides of triangles are given below. Determine which of them are right triangles? In case of a right triangle, write the length of its hypotenuse.

(i) 7 cm, 24 cm, 25 cm

(ii) 3 cm, 8 cm, 6 cm

(iii) 50 cm, 80 cm, 100 cm

(iv) 13 cm, 12 cm, 5 cm

Answer :

(i) It is given that the sides of the triangle are 7 cm, 24 cm, and 25 cm.

Squaring the lengths of these sides, we will obtain 49, 576, and 625.

49 + 576 = 625

Or, $7^2 + 24^2 = 25^2$

The sides of the given triangle are satisfying Pythagoras theorem.

Therefore, it is a right triangle.

We know that the longest side of a right triangle is the hypotenuse.

Therefore, the length of the hypotenuse of this triangle is 25 cm.

(ii) It is given that the sides of the triangle are 3 cm, 8 cm, and 6 cm.

Squaring the lengths of these sides, we will obtain 9, 64, and 36.

However, 9 + 36 ≠ 64

Or, $3^2 + 6^2 \neq 8^2$

Clearly, the sum of the squares of the lengths of two sides is not equal to the square of the length of the third side.

Therefore, the given triangle is not satisfying Pythagoras theorem.

Hence, it is not a right triangle.

(iii)Given that sides are 50 cm, 80 cm, and 100 cm.

Squaring the lengths of these sides, we will obtain 2500, 6400, and 10000.

However, 2500 + 6400 ≠ 10000

Or, $50^2 + 80^2 \neq 100^2$

Clearly, the sum of the squares of the lengths of two sides is not equal to the square of the length of the third side.

Therefore, the given triangle is not satisfying Pythagoras theorem.

Hence, it is not a right triangle.

(iv)Given that sides are 13 cm, 12 cm, and 5 cm.

Squaring the lengths of these sides, we will obtain 169, 144, and 25.

Clearly, 144 +25 = 169

Or, $12^2 + 5^2 = 13^2$

The sides of the given triangle are satisfying Pythagoras theorem.

Therefore, it is a right triangle.

We know that the longest side of a right triangle is the hypotenuse.

Therefore, the length of the hypotenuse of this triangle is 13 cm.

Q2 :

PQR is a triangle right angled at P and M is a point on QR such that PM ⊥ QR. Show that PM^2 = QM x MR.

Answer :

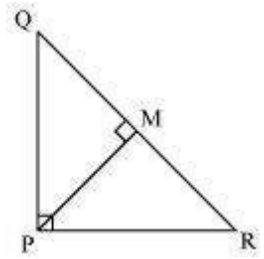

Let $\angle MPR = x$

In ΔMPR,

$\angle MRP = 180^\circ - 90^\circ - x$

$\angle MRP = 90^\circ - x$

Similarly, in ΔMPQ,

$\angle MPQ = 90^\circ - \angle MPR$

$= 90^\circ - x$

$\angle MQP = 180^\circ - 90^\circ - (90^\circ - x)$

$\angle MQP = x$

In ΔQMP and ΔPMR,

$\angle MPQ = \angle MRP$

$\angle PMQ = \angle RMP$

$\angle MQP = \angle MPR$

$\therefore \Delta QMP \sim \Delta PMR$ (By AAA similarity criterion)

$\Rightarrow \frac{QM}{PM} = \frac{MP}{MR}$

$\Rightarrow PM^2 = QM \times MR$

Q3 :

ABC is an isosceles triangle right angled at C. prove that $AB^2 = 2\ AC^2$.

Answer :

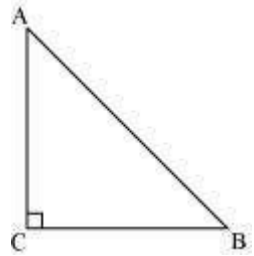

Given that ΔABC is an isosceles triangle.

∴ AC = CB

Applying Pythagoras theorem in ΔABC (i.e., right-angled at point C), we obtain

$AC^2 + CB^2 = AB^2$

$\Rightarrow AC^2 + AC^2 = AB^2$ $(AC = CB)$

$\Rightarrow 2AC^2 = AB^2$

Q4 :

ABC is an isosceles triangle with AC = BC. If $AB^2 = 2\ AC^2$, prove that ABC is a right triangle.

Answer :

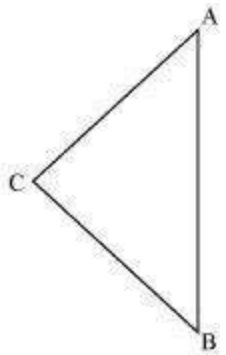

Given that,

$$AB^2 = 2AC^2$$
$$\Rightarrow AB^2 = AC^2 + AC^2$$
$$\Rightarrow AB^2 = AC^2 + BC^2 \quad (\text{As } AC = BC)$$

The triangle is satisfying the pythagoras theorem.

Therefore, the given triangle is a right - angled triangle.

Q5 :

ABC is an equilateral triangle of side 2*a*. Find each of its altitudes.

Answer :

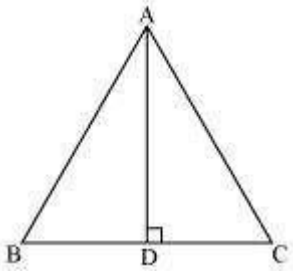

Let AD be the altitude in the given equilateral triangle, ΔABC.

We know that altitude bisects the opposite side.

∴ BD = DC = *a*

In ΔADB,

$\angle ADB = 90°$

Applying pythagoras theorem, we obtain

$AD^2 + DB^2 = AB^2$

$\Rightarrow AD^2 + a^2 = (2a)^2$

$\Rightarrow AD^2 + a^2 = 4a^2$

$\Rightarrow AD^2 = 3a^2$

$\Rightarrow AD = a\sqrt{3}$

In an equilateral triangle, all the altitudes are equal in length.

Therefore, the length of each altitude will be $\sqrt{3}a$.

Q6 :

Prove that the sum of the squares of the sides of rhombus is equal to the sum of the squares of its diagonals.

Answer :

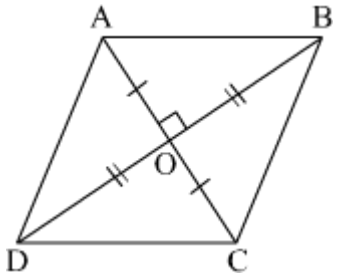

In ΔAOB, ΔBOC, ΔCOD, ΔAOD,

Applying Pythagoras theorem, we obtain

$$AB^2 = AO^2 + OB^2 \quad \ldots (1)$$
$$BC^2 = BO^2 + OC^2 \quad \ldots (2)$$
$$CD^2 = CO^2 + OD^2 \quad \ldots (3)$$
$$AD^2 = AO^2 + OD^2 \quad \ldots (4)$$

Adding all these equations, we obtain

$$AB^2 + BC^2 + CD^2 + AD^2 = 2\left(AO^2 + OB^2 + OC^2 + OD^2\right)$$
$$= 2\left(\left(\frac{AC}{2}\right)^2 + \left(\frac{BD}{2}\right)^2 + \left(\frac{AC}{2}\right)^2 + \left(\frac{BD}{2}\right)^2\right)$$

(Diagonals bisect each other)

$$= 2\left(\frac{(AC)^2}{2} + \frac{(BD)^2}{2}\right)$$
$$= (AC)^2 + (BD)^2$$

Q7 :

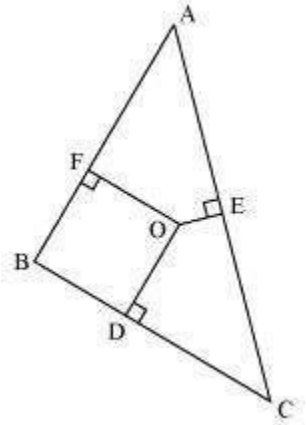

In the following figure, O is a point in the interior of a triangle ABC, OD ⊥ BC, OE ⊥ AC and OF ⊥ AB. Show that

(i) $OA^2 + OB^2 + OC^2 - OD^2 - OE^2 - OF^2 = AF^2 + BD^2 + CE^2$

(ii) $AF^2 + BD^2 + CE^2 = AE^2 + CD^2 + BF^2$

Answer :

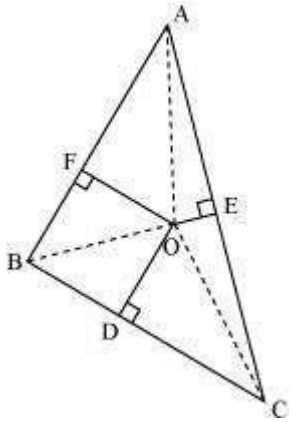

Join OA, OB, and OC.

(i) Applying Pythagoras theorem in ΔAOF, we obtain

$$OA^2 = OF^2 + AF^2$$

Similarly, in ΔBOD,

$$OB^2 = OD^2 + BD^2$$

Similarly, in ΔCOE,

$$OC^2 = OE^2 + EC^2$$

Adding these equations,

$$OA^2 + OB^2 + OC^2 = OF^2 + AF^2 + OD^2 + BD^2 + OE^2 + EC^2$$

$$OA^2 + OB^2 + OC^2 - OD^2 - OE^2 - OF^2 = AF^2 + BD^2 + EC^2$$

(ii) From the above result,

$$AF^2 + BD^2 + EC^2 = \left(OA^2 - OE^2\right) + \left(OC^2 - OD^2\right) + \left(OB^2 - OF^2\right)$$

$$\therefore AF^2 + BD^2 + EC^2 = AE^2 + CD^2 + BF^2$$

Q8 :

A ladder 10 m long reaches a window 8 m above the ground. Find the distance of the foot of the ladder from base of the wall.

Answer :

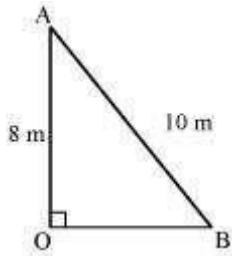

Let OA be the wall and AB be the ladder.

Therefore, by Pythagoras theorem,

$$AB^2 = OA^2 + BO^2$$
$$(10\ m)^2 = (8\ m)^2 + OB^2$$
$$100\ m^2 = 64\ m^2 + OB^2$$
$$OB^2 = 36\ m^2$$
$$OB = 6\ m$$

Therefore, the distance of the foot of the ladder from the base of the wall is

6 m.

Q9 :

A guy wire attached to a vertical pole of height 18 m is 24 m long and has a stake attached to the other end. How far from the base of the pole should the stake be driven so that the wire will be taut?

Answer :

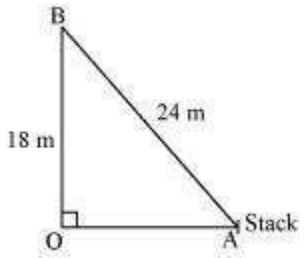

Let OB be the pole and AB be the wire.

By Pythagoras theorem,

$$AB^2 = OB^2 + OA^2$$
$$(24\ m)^2 = (18\ m)^2 + OA^2$$
$$OA^2 = (576 - 324)m^2 = 252\ m^2$$
$$OA = \sqrt{252}\ m = \sqrt{6 \times 6 \times 7}\ m = 6\sqrt{7}\ m$$

Therefore, the distance from the base is $6\sqrt{7}$ m.

Q10 :

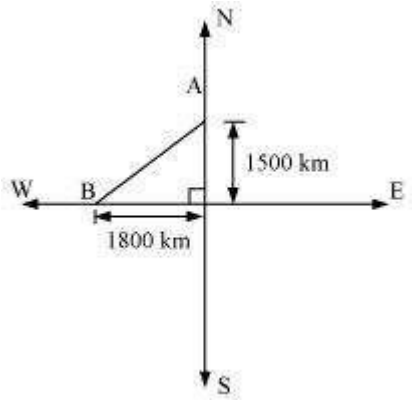

An aeroplane leaves an airport and flies due north at a speed of 1,000 km per hour. At the same time, another aeroplane leaves the same airport and flies due west at a speed of 1,200 km per hour. How far apart will be the two planes after $1\frac{1}{2}$ hours?

Answer :

Distance travelled by the plane flying towards north in $1\frac{1}{2}\text{hrs} = 1,000 \times 1\frac{1}{2} = 1,500 \text{ km}$

Similarly, distance travelled by the plane flying towards west in $1\frac{1}{2}\text{hrs} = 1,200 \times 1\frac{1}{2} = 1,800 \text{ km}$

Let these distances be represented by OA and OB respectively.

Applying Pythagoras theorem,

Distance between these planes after $1\frac{1}{2}\text{hrs}$, AB = $\sqrt{OA^2 + OB^2}$

$$= \left(\sqrt{(1,500)^2 + (1,800)^2}\right)\text{km} = \left(\sqrt{2250000 + 3240000}\right)\text{km}$$

$$= \left(\sqrt{5490000}\right)\text{km} = \left(\sqrt{9 \times 610000}\right)\text{km} = 300\sqrt{61} \text{ km}$$

Therefore, the distance between these planes will be $300\sqrt{61}$ km after $1\frac{1}{2}\text{hrs}$.

Q11 :

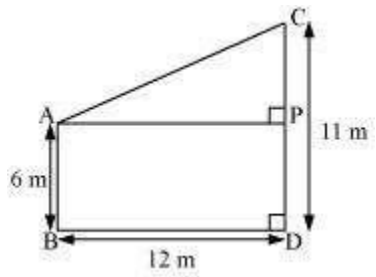

Two poles of heights 6 m and 11 m stand on a plane ground. If the distance between the feet of the poles is 12 m, find the distance between their tops.

Answer :

Let CD and AB be the poles of height 11 m and 6 m.

Therefore, CP = 11 - 6 = 5 m

From the figure, it can be observed that AP = 12m

Applying Pythagoras theorem for ΔAPC, we obtain

$$AP^2 + PC^2 = AC^2$$
$$(12\text{ m})^2 + (5\text{ m})^2 = AC^2$$
$$AC^2 = (144 + 25)\text{m}^2 = 169\text{ m}^2$$
$$AC = 13\text{ m}$$

Therefore, the distance between their tops is 13 m.

Q12 :

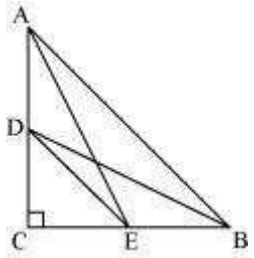

D and E are points on the sides CA and CB respectively of a triangle ABC right angled at C. Prove that $AE^2 + BD^2 = AB^2 + DE^2$

Answer :

Applying Pythagoras theorem in ΔACE, we obtain

$AC^2 + CE^2 = AE^2$ ... (1)

Applying Pythagoras theorem in ΔBCD, we obtain

$BC^2 + CD^2 = BD^2$ ... (2)

Using equation (1) and equation (2), we obtain

$AC^2 + CE^2 + BC^2 + CD^2 = AE^2 + BD^2$ ... (3)

Applying Pythagoras theorem in ΔCDE, we obtain

$DE^2 = CD^2 + CE^2$

Applying Pythagoras theorem in ΔABC, we obtain

$AB^2 = AC^2 + CB^2$

Putting the values in equation (3), we obtain

$DE^2 + AB^2 = AE^2 + BD^2$

Q13 :

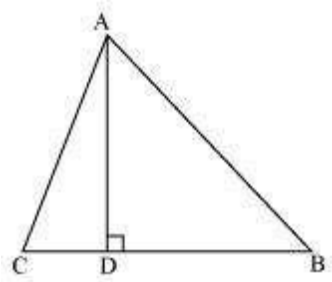

The perpendicular from A on side BC of a ΔABC intersect BC at D such that DB = 3 CD. Prove that 2 AB^2 = 2 AC^2 + BC^2

Answer :

Applying Pythagoras theorem for ΔACD, we obtain

$AC^2 = AD^2 + DC^2$

$AD^2 = AC^2 - DC^2$ ... (1)

Applying Pythagoras theorem in ΔABD, we obtain

$$AB^2 = AD^2 + DB^2$$

$$AD^2 = AB^2 - DB^2 \qquad \ldots (2)$$

From equation (1) and equation (2), we obtain

$$AC^2 - DC^2 = AB^2 - DB^2 \qquad \ldots (3)$$

It is given that $3DC = DB$

$$\therefore DC = \frac{BC}{4} \text{ and } DB = \frac{3BC}{4}$$

Putting these values in equation (3), we obtain

$$AC^2 - \left(\frac{BC}{4}\right)^2 = AB^2 - \left(\frac{3BC}{4}\right)^2$$

$$AC^2 - \frac{BC^2}{16} = AB^2 - \frac{9BC^2}{16}$$

$$16AC^2 - BC^2 = 16AB^2 - 9BC^2$$

$$16AB^2 - 16AC^2 = 8BC^2$$

$$2AB^2 = 2AC^2 + BC^2$$

Q14 :

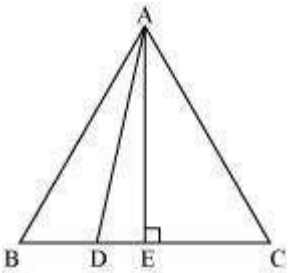

In an equilateral triangle ABC, D is a point on side BC such that BD = $\frac{1}{3}$ BC. Prove that 9 AD^2 = 7 AB^2.

Answer :

Let the side of the equilateral triangle be *a*, and AE be the altitude of ΔABC.

$\therefore$ BE = EC = $\frac{BC}{2} = \frac{a}{2}$

And, AE = $\frac{a\sqrt{3}}{2}$

Given that, BD = $\frac{1}{3}$ BC

∴ BD = $\frac{a}{3}$

DE = BE - BD = $\frac{a}{2}-\frac{a}{3}=\frac{a}{6}$

Applying Pythagoras theorem in ΔADE, we obtain

$AD^2 = AE^2 + DE^2$

$$AD^2 = \left(\frac{a\sqrt{3}}{2}\right)^2 + \left(\frac{a}{6}\right)^2$$
$$= \left(\frac{3a^2}{4}\right) + \left(\frac{a^2}{36}\right)$$
$$= \frac{28a^2}{36}$$
$$= \frac{7}{9}AB^2$$

⇒ $9\ AD^2 = 7\ AB^2$

Q15 :

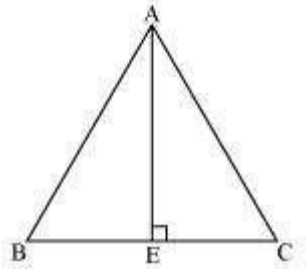

In an equilateral triangle, prove that three times the square of one side is equal to four times the square of one of its altitudes.

Answer :

Let the side of the equilateral triangle be *a*, and AE be the altitude of ΔABC.

∴ BE = EC = $\frac{BC}{2} = \frac{a}{2}$

Applying Pythagoras theorem in ΔABE, we obtain

$AB^2 = AE^2 + BE^2$

$$a^2 = AE^2 + \left(\frac{a}{2}\right)^2$$

$$AE^2 = a^2 - \frac{a^2}{4}$$

$$AE^2 = \frac{3a^2}{4}$$

$4AE^2 = 3a^2$

⇒ 4 × (Square of altitude) = 3 × (Square of one side)

Q16 :

Tick the correct answer and justify: In ΔABC, AB = $6\sqrt{3}$ cm, AC = 12 cm and BC = 6 cm.
The angle B is:

(A) 120° (B) 60°

(C) 90° (D) 45°

Answer :

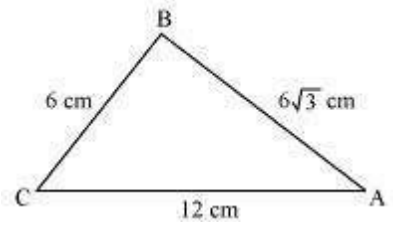

Given that, AB = $6\sqrt{3}$ cm, AC = 12 cm, and BC = 6 cm
It can be observed that

$AB^2 = 108$

$AC^2 = 144$

And, $BC^2 = 36$

$AB^2 + BC^2 = AC^2$

The given triangle, ΔABC, is satisfying Pythagoras theorem.

Therefore, the triangle is a right triangle, right-angled at B.

∴ ∠B = 90°

Hence, the correct answer is (C).

Exercise 6.6

Q1 :

In the given figure, PS is the bisector of ∠QPR of ΔPQR. Prove that $\frac{QS}{SR} = \frac{PQ}{PR}$ **.**

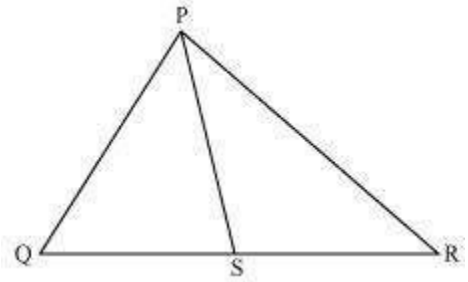

Answer :

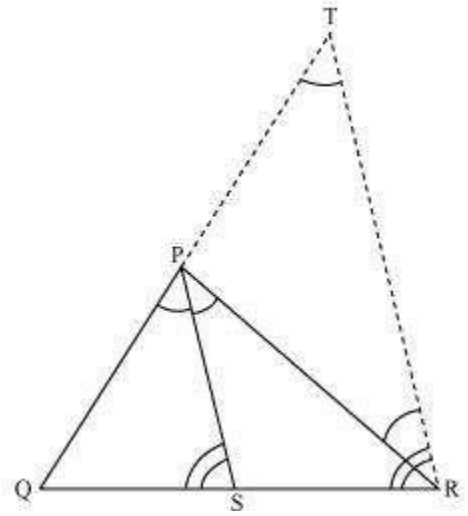

Let us draw a line segment RT parallel to SP which intersects extended line segment QP at point T.

Given that, PS is the angle bisector of ∠QPR.

∠QPS = ∠SPR … (1)

By construction,

∠SPR = ∠PRT (As PS || TR) … (2)

∠QPS = ∠QTR (As PS || TR) … (3)

Using these equations, we obtain

∠PRT = ∠QTR

∴ PT = PR

By construction,

PS || TR

By using basic proportionality theorem for ΔQTR,
QSSR=QPPT
⇒QSSR

Q2 :

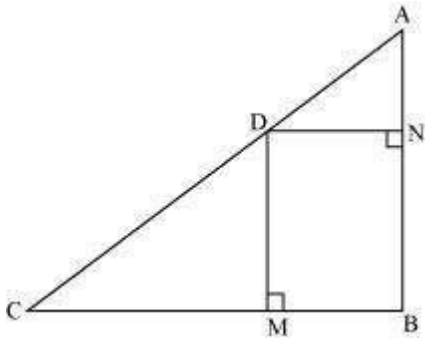

In the given figure, D is a point on hypotenuse AC of ΔABC, DM ⊥ BC and DN ⊥ AB, Prove that:

(i) DM^2 = DN.MC

(ii) DN^2 = DM.AN

Answer :

(i)

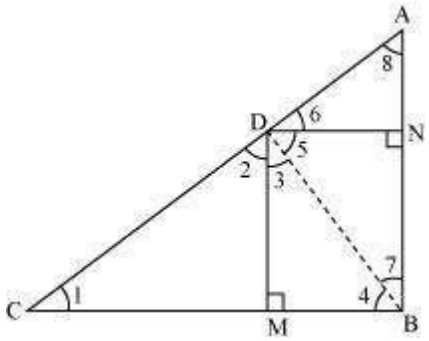

Let us join DB.

We have, DN || CB, DM || AB, and ∠B = 90°

∴ DMBN is a rectangle.

∴ DN = MB and DM = NB

The condition to be proved is the case when D is the foot of the perpendicular drawn from B to AC.

∴ ∠CDB = 90°

⇒ ∠2 + ∠3 = 90° ... (1)

In ΔCDM,

∠1 + ∠2 + ∠DMC = 180°

⇒ ∠1 + ∠2 = 90° ... (2)

In ΔDMB,

∠3 + ∠DMB + ∠4 = 180°

⇒ ∠3 + ∠4 = 90° … (3)

From equation (1) and (2), we obtain

∠1 = ∠3

From equation (1) and (3), we obtain

∠2 = ∠4

In ΔDCM and ΔBDM,

∠1 = ∠3 (Proved above)

∠2 = ∠4 (Proved above)

∴ ΔDCM Ã¢Ë†Â¼ ΔBDM (AA similarity criterion)

$$\Rightarrow \frac{BM}{DM} = \frac{DM}{MC}$$

$$\Rightarrow \frac{DN}{DM} = \frac{DM}{MC} \qquad (BM = DN)$$

⇒ DM^2 = DN × MC

(ii) In right triangle DBN,

∠5 + ∠7 = 90° … (4)

In right triangle DAN,

∠6 + ∠8 = 90° … (5)

D is the foot of the perpendicular drawn from B to AC.

∴ ∠ADB = 90°

⇒ ∠5 + ∠6 = 90° … (6)

From equation (4) and (6), we obtain

∠6 = ∠7

From equation (5) and (6), we obtain

∠8 = ∠5

In ΔDNA and ΔBND,

∠6 = ∠7 (Proved above)

∠8 = ∠5 (Proved above)

∴ ΔDNA Ã¢Ë†Â¼ ΔBND (AA similarity criterion)

$$\Rightarrow \frac{AN}{DN} = \frac{DN}{NB}$$

⇒ DN^2 = AN × NB

$\Rightarrow DN^2 = AN \times DM$ (As NB = DM)

Q3 :

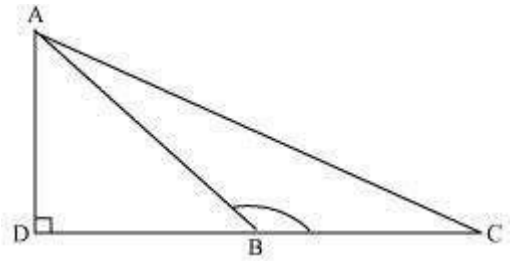

In the given figure, ABC is a triangle in which $\angle$ ABC> 90° and AD $\perp$ CB produced. Prove that $AC^2 = AB^2 + BC^2 + 2BC.BD$.

Answer :

Applying Pythagoras theorem in ΔADB, we obtain

$AB^2 = AD^2 + DB^2$ ... (1)

Applying Pythagoras theorem in ΔACD, we obtain

$AC^2 = AD^2 + DC^2$

$AC^2 = AD^2 + (DB + BC)^2$

$AC^2 = AD^2 + DB^2 + BC^2 + 2DB \times BC$

$AC^2 = AB^2 + BC^2 + 2DB \times BC$ [Using equation (1)]

Q4 :

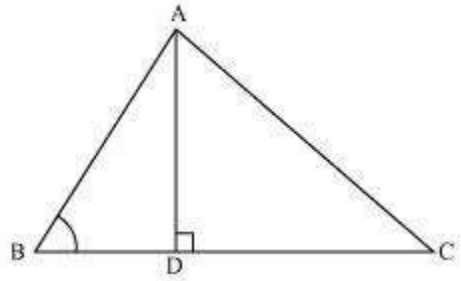

In the given figure, ABC is a triangle in which $\angle$ ABC < 90° and AD $\perp$ BC. Prove that $AC^2 = AB^2 + BC^2 - 2BC.BD$.

Answer :

Applying Pythagoras theorem in ΔADB, we obtain

$AD^2 + DB^2 = AB^2$

$\Rightarrow AD^2 = AB^2 - DB^2$ ... (1)

Applying Pythagoras theorem in ΔADC, we obtain

$AD^2 + DC^2 = AC^2$

$AB^2 - BD^2 + DC^2 = AC^2$ [Using equation (1)]

$AB^2 - BD^2 + (BC - BD)^2 = AC^2$

$AC^2 = AB^2 - BD^2 + BC^2 + BD^2 - 2BC \times BD$

$= AB^2 + BC^2 - 2BC \times BD$

Q5 :

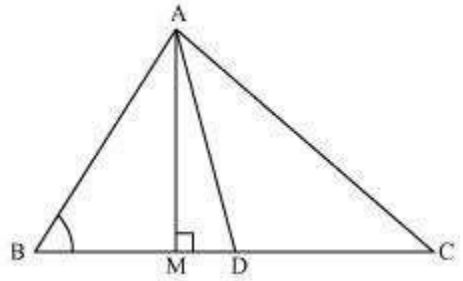

In the given figure, AD is a median of a triangle ABC and AM ⊥ BC. Prove that:

(i) $AC^2 = AD^2 + BC.DM + \left(\frac{BC}{2}\right)^2$

(ii) $AB^2 = AD^2 - BC.DM + \left(\frac{BC}{2}\right)^2$

(iii) $AC^2 + AB^2 = 2AD^2 + \frac{1}{2}BC^2$

Answer :

(i) Applying Pythagoras theorem in ΔAMD, we obtain

$AM^2 + MD^2 = AD^2$ ... (1)

Applying Pythagoras theorem in ΔAMC, we obtain

$AM^2 + MC^2 = AC^2$

$AM^2 + (MD + DC)^2 = AC^2$

$(AM^2 + MD^2) + DC^2 + 2MD.DC = AC^2$

$AD^2 + DC^2 + 2MD.DC = AC^2$ [Using equation (1)]

Using the result, $DC = \frac{BC}{2}$, we obtain

$$AD^2 + \left(\frac{BC}{2}\right)^2 + 2MD.\left(\frac{BC}{2}\right) = AC^2$$

$$AD^2 + \left(\frac{BC}{2}\right)^2 + MD \times BC = AC^2$$

(ii) Applying Pythagoras theorem in ΔABM, we obtain

$AB^2 = AM^2 + MB^2$

$= (AD^2 - DM^2) + MB^2$

$= (AD^2 - DM^2) + (BD - MD)^2$

$= AD^2 - DM^2 + BD^2 + MD^2 - 2BD \times MD$

$= AD^2 + BD^2 - 2BD \times MD$

$$= AD^2 + \left(\frac{BC}{2}\right)^2 - 2\left(\frac{BC}{2}\right) \times MD$$

$$= AD^2 + \left(\frac{BC}{2}\right)^2 - BC \times MD$$

(iii)Applying Pythagoras theorem in ΔABM, we obtain

$AM^2 + MB^2 = AB^2$ ... (1)

Applying Pythagoras theorem in ΔAMC, we obtain

$AM^2 + MC^2 = AC^2$ ... (2)

Adding equations (1) and (2), we obtain

$2AM^2 + MB^2 + MC^2 = AB^2 + AC^2$

$2AM^2 + (BD - DM)^2 + (MD + DC)^2 = AB^2 + AC^2$

$2AM^2 + BD^2 + DM^2 - 2BD.DM + MD^2 + DC^2 + 2MD.DC = AB^2 + AC^2$

$2AM^2 + 2MD^2 + BD^2 + DC^2 + 2MD\ (-BD + DC) = AB^2 + AC^2$

$$2\left(AM^2 + MD^2\right) + \left(\frac{BC}{2}\right)^2 + \left(\frac{BC}{2}\right)^2 + 2MD\left(-\frac{BC}{2} + \frac{BC}{2}\right) = AB^2 + AC^2$$

$$2AD^2 + \frac{BC^2}{2} = AB^2 + AC^2$$